Algebra Review

Question 1

Simplify

$$n + n + n + n + n$$

.....

(1 mark)

Question 2

Multiply out

$$4(y + 9)$$

.....

(1 mark)

Question 3

Simplify fully

$$7a + 3a - 4a$$

.....

(1 mark)

Question 4

Multiply out

$$6(n-2)$$

.....

(1 mark)

Question 5

$$a = 5b = 3$$

Work out the value of $4a + 2b$

.....

(2 marks)

Question 6

(a) Simplify

$$4p \times 5q$$

.....

(1 mark)

Question 7

Expand

$$3(2y-5)$$

.....

(1 mark)

Question 8

Ben is n years old.

Colin is three years younger than Ben.

Write down an expression, in terms of n, for Colin's age.

.....

(1 mark)

Question 9

Simplify:

$$\frac{15d}{5}$$

.....

Question 10

Expand

$$x(x+2)$$

.....

(2 marks)

Question 11

Simplify:

$$6x \times 2x$$

.....

Question 12

Bob has twice as much money as Charles, who has c euros.

Give an expression for how much money Bob has.

Euros: .....

Question 13

Simplify:

$$7x + 2y + x + 5y$$

.....

Question 14

Simplify:

$$\frac{8a^6}{2a^3}$$

.....

Question 15

Expand

$$2m(m + 3)$$

.....

(1 mark)

Question 16

Work out the value of $\frac{p+7}{3}$ when $p = 2$.

.....

(1 mark)

Question 17

I think of a number x, triple my number then take away 2. Give an expression for my new number.

.....

Question 18

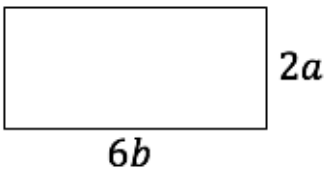

Find a simplified expression for the area of the rectangle drawn below.

.....

Question 19

Simplify

$$5x + 4y + x - 7y$$

.....

(2 marks)

Question 20

Compasses cost $c$pence each.
Rulers cost $r$pence each.

Write down an expression for the total cost, in pence, of 2 compasses and 4 rulers.

.....

(2 marks)

Question 21

Expand the brackets and collect like terms

$$4(x+3)+6(5x+2)$$

.....

Question 22

Simplify

$$4p^3q^5 \times 6p^2q$$

.....

(2 marks)

Question 23

Expand and simplify

$$3(c-7)+2(3c+4)$$

.....

(2 marks)

Question 24

Simplify

$$\frac{32q^9r^4}{4q^3r}$$

.....

(2 marks)

Question 25

$$C = 5a + 4d$$

Work out the value of C when $a = -3$ and $d = 6$

$C =$ .....

(2 marks)

Question 26

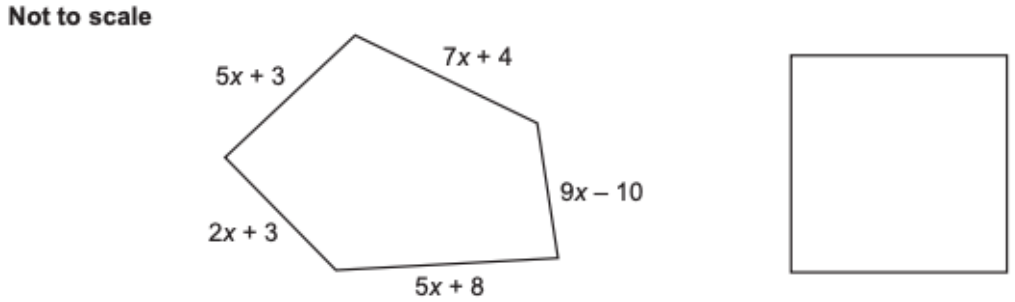

The perimeter of the pentagon is equal to the perimeter of the square.

Find an expression for the length of one side of the square.
Give your answer in terms of x in its simplest form.

.....

(4 marks)

Question 27

$$P = 5g + h^2$$

Find the value of P when $g = 3$ and $h = -4$

$P =$ .....

(2 marks)

Question 28

Expand and simplify $4(2d + 3) - 2(3d - 5)$

.....

(2 marks)

Answers

Question 1

$5n$

$5n$	B1	for $5n$

Question 2

$4y + 36$

$4y + 36$	B1

Question 3

$6a$

$6a$	B1	Accept $6 \times a$ or $a \times 6$ but not $a6$

Question 4

$6n - 12$

$6n - 12$	1	B1

Question 5

26

26	2	M1 for correct substitution into expression $4\times5 + 2 \times3$ A1 cao

Question 6

$20pq$

$20pq$	1	B1 for $20pq$ oe

Question 7

$6y - 15$

$6y - 15$	1	B1 cao

Question 8

$n - 3$

$n - 3$	1	B1 for $n - 3$ or $1n - 3$ or $-3 + n$ (condone use of N)

Question 9

$3d$

Question 10

$x^2 + 2x$

$x^2 + 2x$	2	M1 for $x \times x + x \times 2$ or two term expression including $x \times x$ (= x^2) or $x \times 2$(= $2x$) A1 cao

Question 11

$12x^2$

By the commutative law,

$$6x \times 2x \equiv 6 \times 2 \times x \times x$$

$$\equiv 12x^2$$

Question 12

Euros: $2c$

Question 13

$8x + 7y$

Question 14

$4a^3$

Question 15

$2m^2 + 6m$

$2m^2 + 6m$	1	B1 cao

Question 16

3

3	1

Question 17

$3x - 2$

Question 18

$12ab$

The area of the rectangle is $6b \times 2a$

By the commutative law, $6b \times 2a \equiv 6 \times 2 \times b \times a$

$$\equiv 12ab$$

Question 19

$6x - 3y$

$6x - 3y$	2	M1 for an attempt to combine terms in x **or** terms in y correctly eg $5x + x(= 6x)$, $4y - 7y(= -3y)$ A1 for $6x - 3y$ oe

Question 20

$2c + 4r$

$2c + 4r$	2	B2 for $2c + 4r$ oe [B1 for $2c$ or $4r$ oe seen] Ignore any Left Hand Side = $2c + 4r$ {Note: ignore units or use of 'p'}

Question 21

$34x + 24$

Question 22

$24p^5q^6$

$24p^5q^6$	2	B2	B1 for 2 of 24, p^5, q^6 correct in a single product with no additional terms **or** $24p^{3+2}q^{5+1}$

Question 23

$9c - 13$

$3c - 21 + 6c + 8$	$9c - 13$	2	M1 A1	For 3 or 4 terms correct

Question 24

$8q^6r^3$

$8q^6r^3$	B2	cao
	(B1	for 2 of 3 terms correct in a single product)

Question 25

$C = 9$

$5 \times -3 + 4 \times 6$ or for -15 or $(+)24$	9	2	M1 A1	oe

Question 26

$7x + 2$

$7x + 2$ final answer	**4**	**B2** for $28x + 8$ or **B1** for $28x + k$ or $jx + 8$ or **M1** for $5x + 3 + 7x + 4 + 9x - 10 + 5x + 8 + 2x + 3$ AND **M1** for *their* $(28x + 8) \div 4$ soi	$j \neq 0$ B1 not from only one side e.g. $5x + 8$ must be an algebraic expression in the form $ax + b$

Question 27

$P = 31$

$5 \times 3 + (-4)^2$ oe	31	2	M1 A1	

Question 28

$2d + 22$

$8d + 12 - 6d + 10$		2	M1	3 out of 4 terms correct with signs correct or 4 terms correct ignoring signs
	$2d + 22$		A1	for $2d + 22$ **or** $2(d + 11)$